Land Features and Contours

Match the land features with their contour lines

1 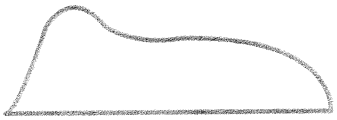 - D

2 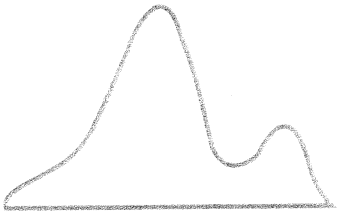 - E

3 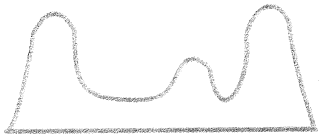 - F

4 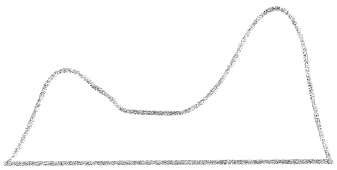 - A

5 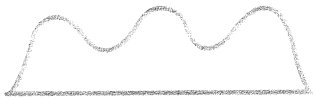 B

6 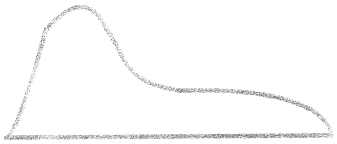 C

7 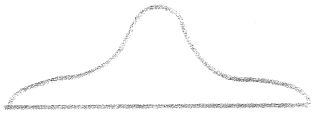 G

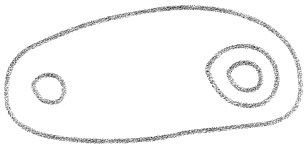 A

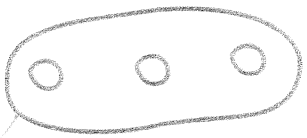 B

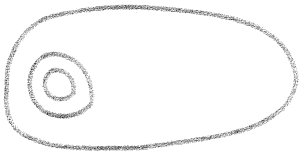 C

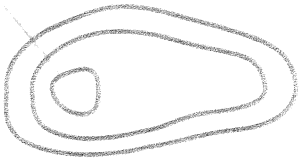 D

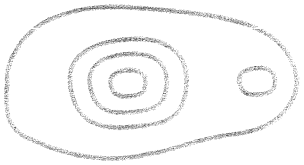 E

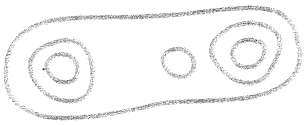 F

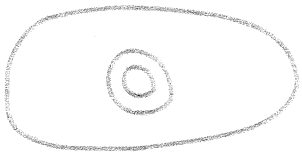 G