Name _____

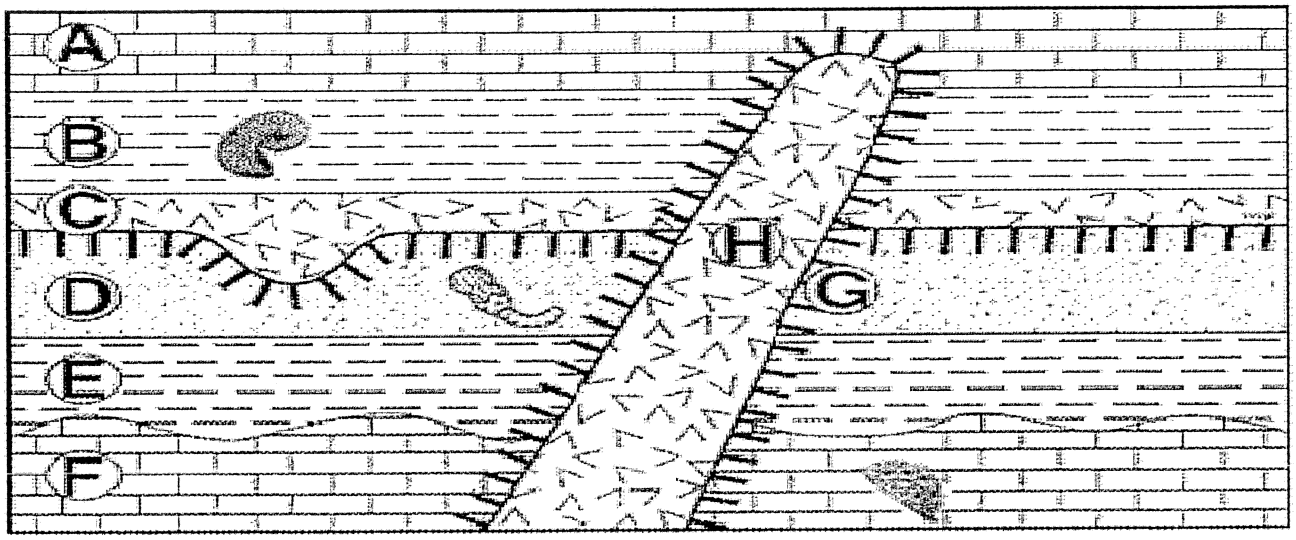

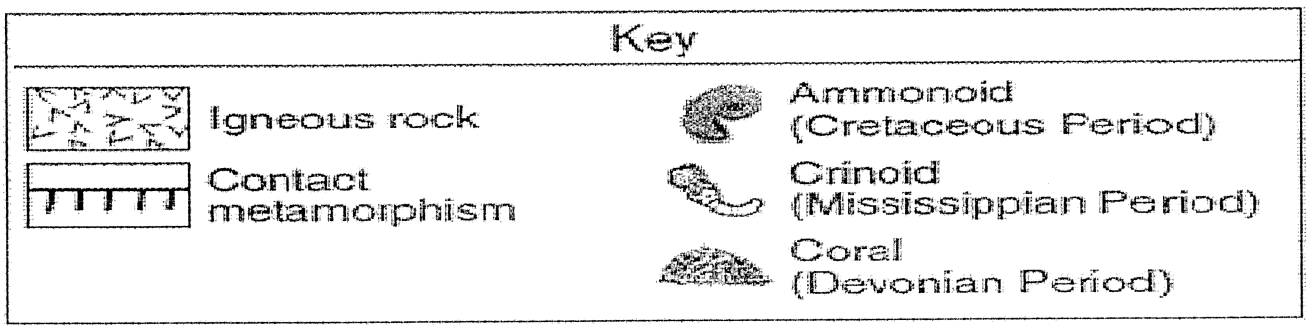

Complete the sequence of events for the following rock outcrop

List the sequence of events

_____

_____

_____

_____

_____

_____

Approximately how old are rock layers F and B?

Approximately how old is rock layer E

Between which two layers is the unconformity? How did the unconformity form?

What is the approximate age of rock layer A?

How are the sedimentary rocks formed?

ow are they weathered and eroded?

ow was rock layer H formed?

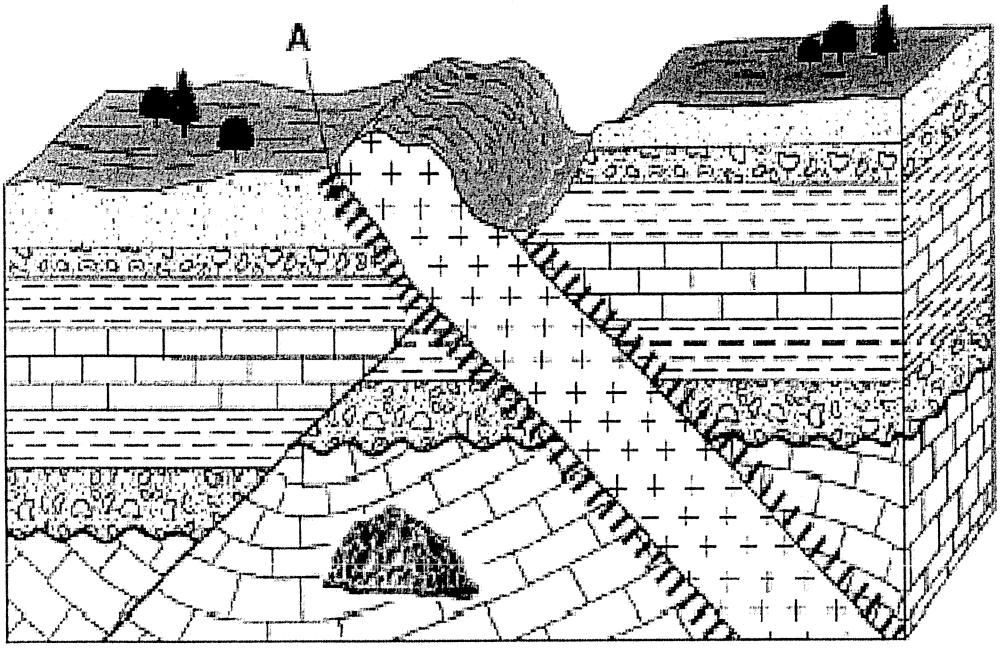

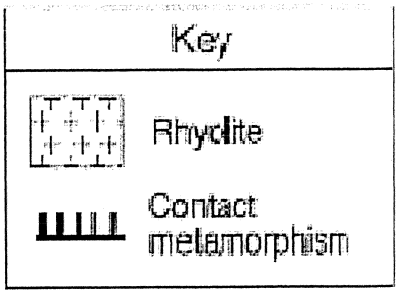

(Not drawn to scale)

List the sequence of events