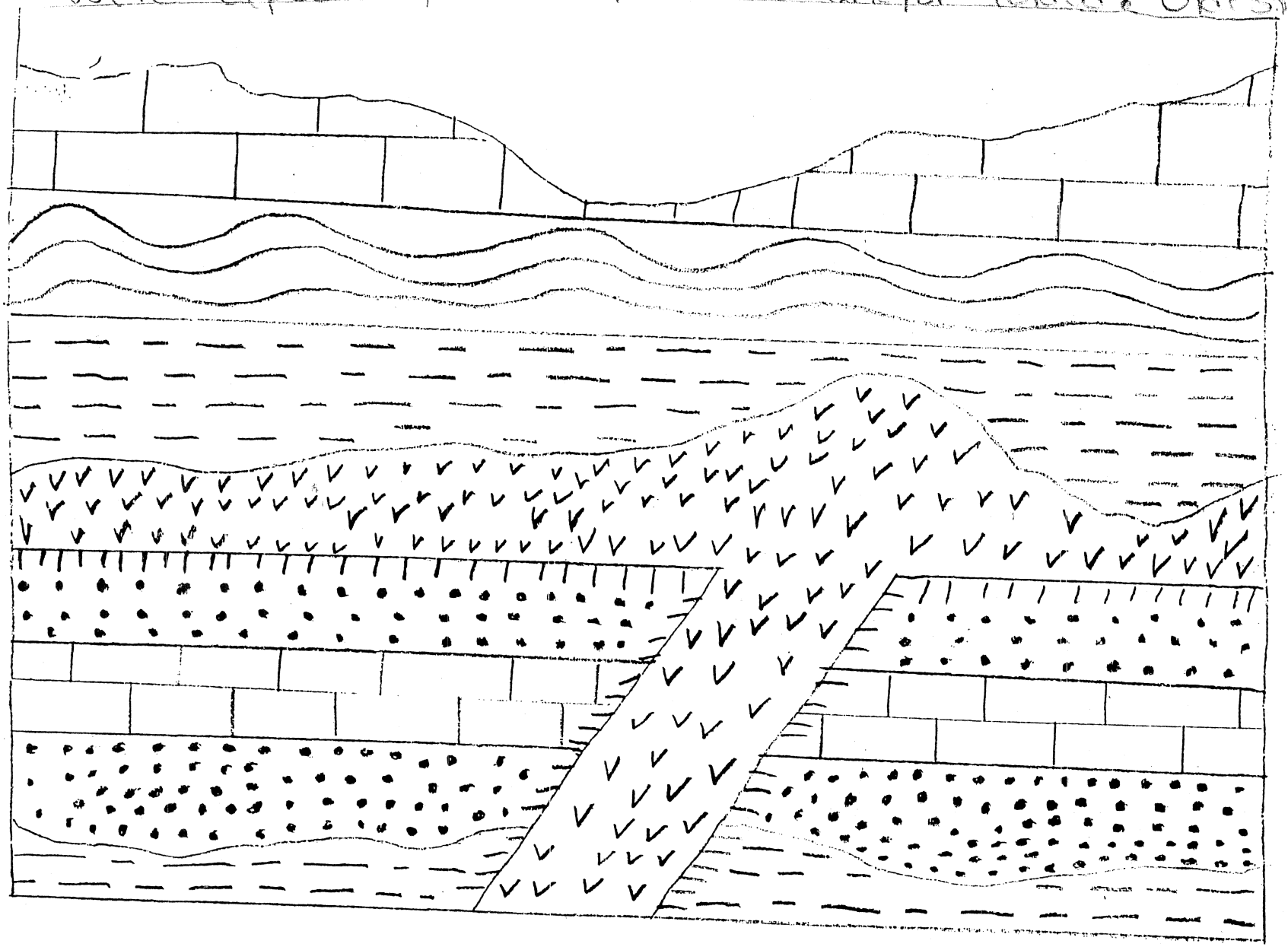

Sequence the order in which the rock layers were deposited, intruded, faulted and/or folded. Oldest → Young

SHALE LIMESTONE SANDSTONE IGNEOUS INTRUSION SLATE

2.

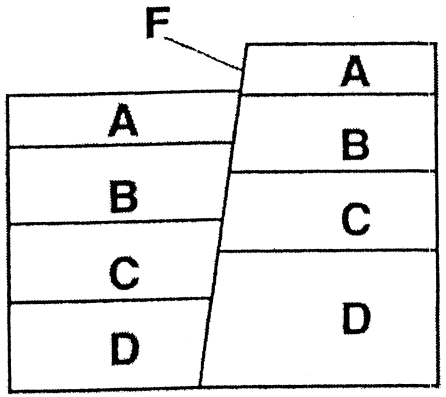

The cross section below shows rock layers *A, B, C, D,* and fault *F*. The rock layers have not been overturned.

Which sequence places the rock layers and fault in order from oldest to youngest?

(1) $D \rightarrow C \rightarrow B \rightarrow A \rightarrow F$
(2) $A \rightarrow B \rightarrow C \rightarrow D \rightarrow F$
(3) $F \rightarrow D \rightarrow C \rightarrow B \rightarrow A$
(4) $F \rightarrow A \rightarrow B \rightarrow C \rightarrow D$

3.

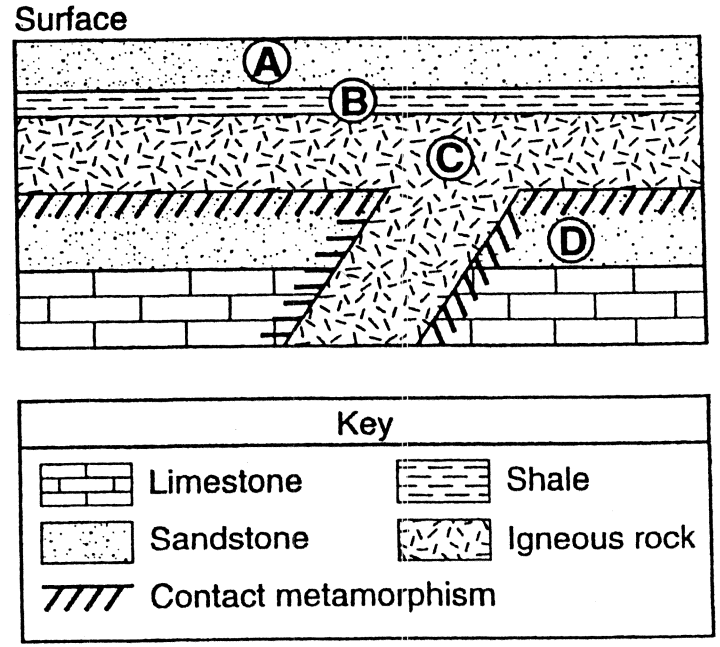

The diagram below shows a geologic cross section. Letters *A* through *D* represent different rock units.

Which sequence correctly shows the age of the lettered rock units, from oldest to youngest?

(1) A → B → C → D
(2) C → D → A → B
(3) D → B → A → C
(4) D → C → B → A